Name_____ Hour_____ **7C Constructing Perpendicular Lines**

Construct a line perpendicular to the given line through the given point.

1.

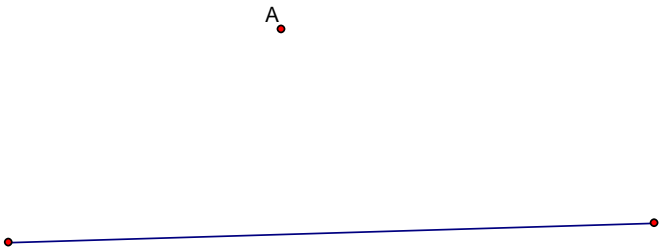

2.

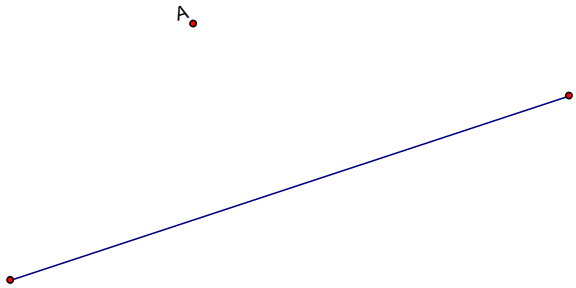

3.

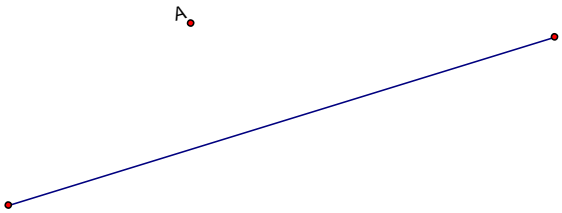

4.

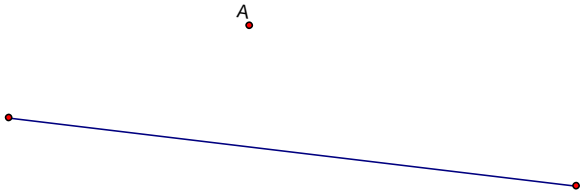

5.

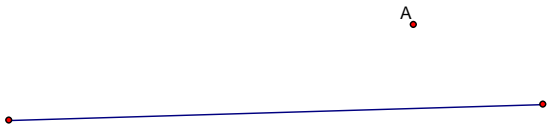

6.

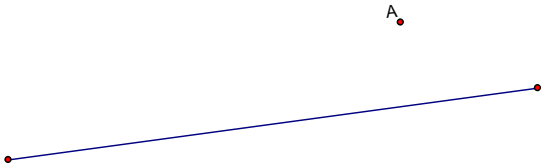

7.

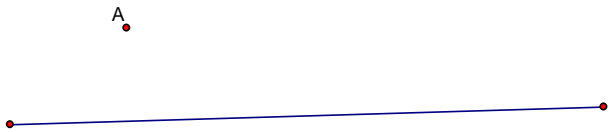

8.

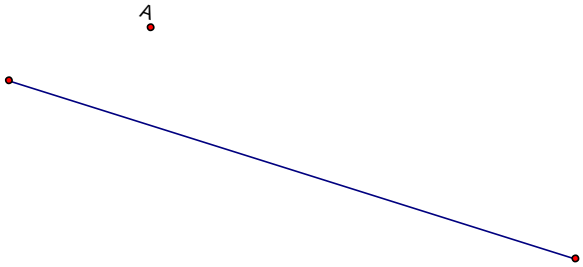

9.

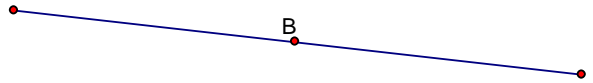

10.

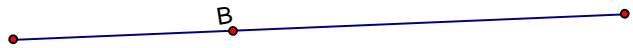

11.

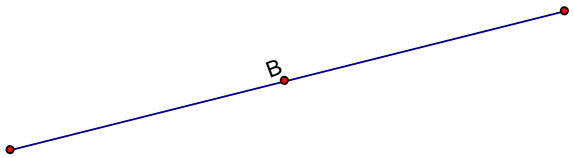

12.

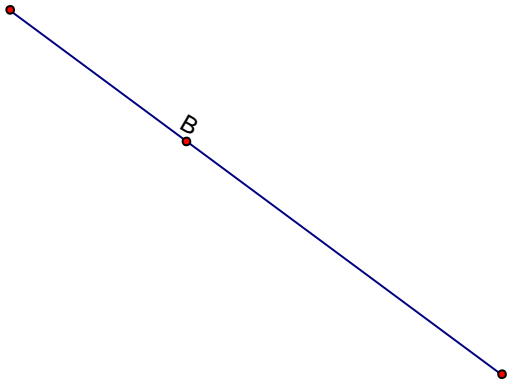

13.

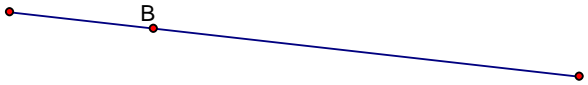

14.

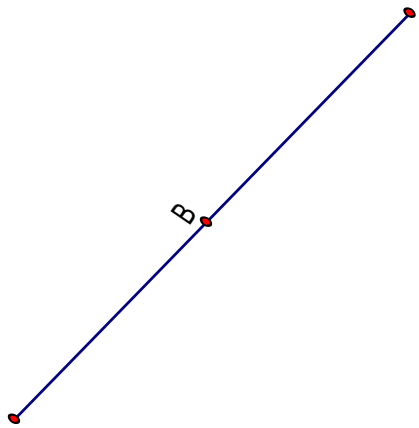

15.

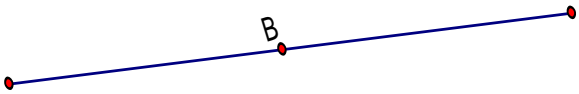

16.

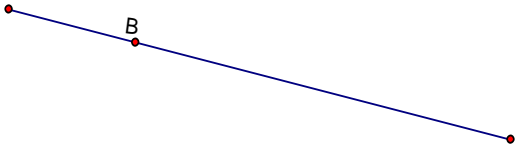